7.1 Practice A
Answers

1. *Sample answer:* adjacent: $\angle ABE$ and $\angle EBD$; $\angle ABC$ and $\angle CBD$; vertical: $\angle ABE$ and $\angle CBD$; $\angle ABC$ and $\angle EBD$

2. *Sample answer:* adjacent: $\angle NHG$ and $\angle GHI$; $\angle JHK$ and $\angle KHL$; vertical: $\angle GHI$ and $\angle KHL$; $\angle IHJ$ and $\angle NHL$

3. adjacent; 148

4. vertical; 142

5. adjacent; 18

6. vertical; 26 #6 - this should be adjacent, not vertical!

7.

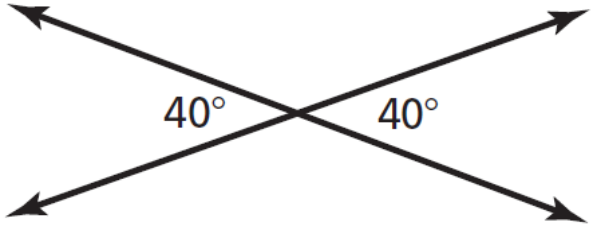

8.

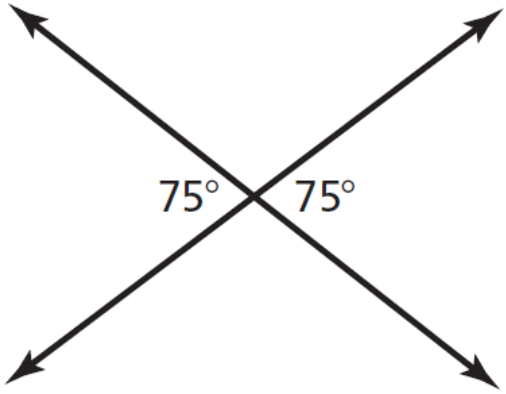

9.

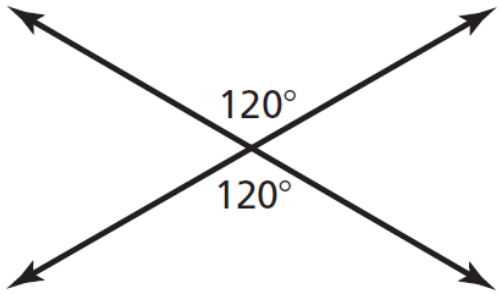

10. a.

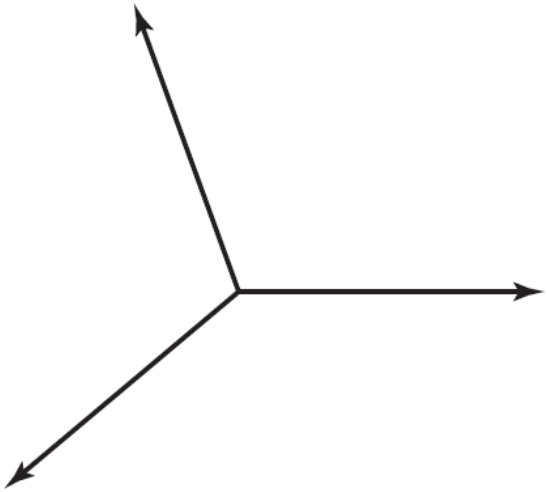

b.

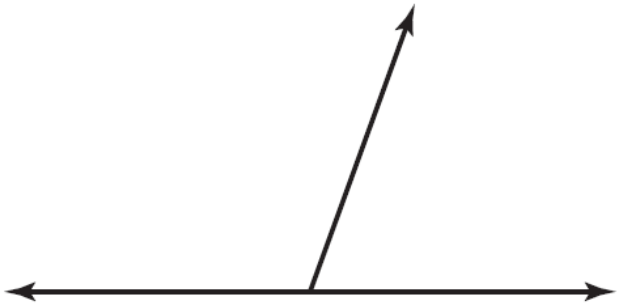

c.

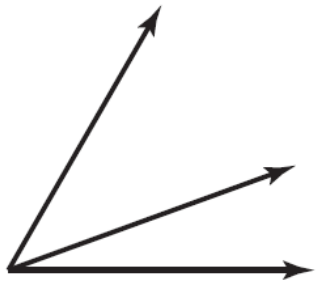

11. $\angle 1 = 48°$,

$\angle 2 = 132°$,

$\angle 3 = 48°$